2A

TAO NAN SCHOOL

PRIMARY ONE MATHEMATICS HOLISTIC ASSESSMENT 2019

REVIEW 3

Name: _____ ( )

Class : Pr 1 ( )

Date: 21 October 2019

Parent's signature : _____ _____

Duration: 45 minutes

20

Read the questions carefully.
Write your answers in the space or boxes provided.

1.

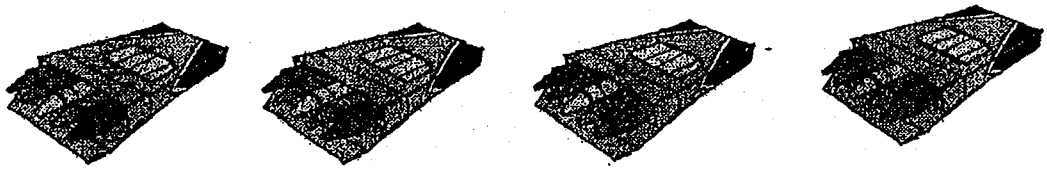

There are 4 boxes.
   Each box has 5 crayons.
   How many crayons are there altogether?

There are [ ] crayons altogether.

2.

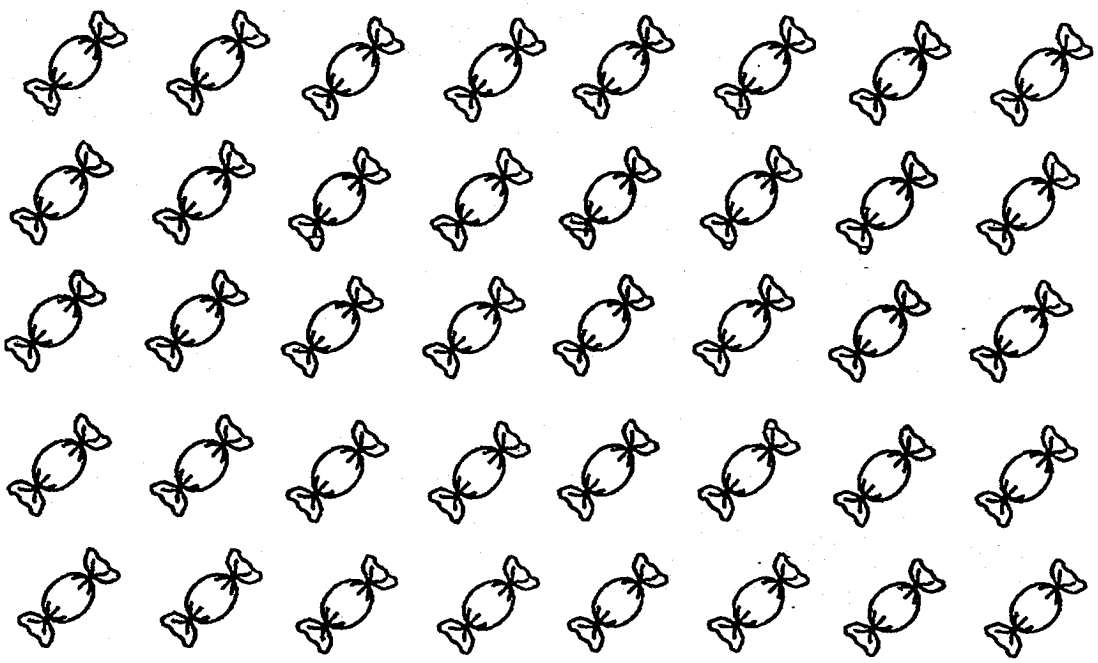

Put 40 sweets equally in 5 groups.
How many sweets are there in each group?

There are ☐ sweets in each group.

3.

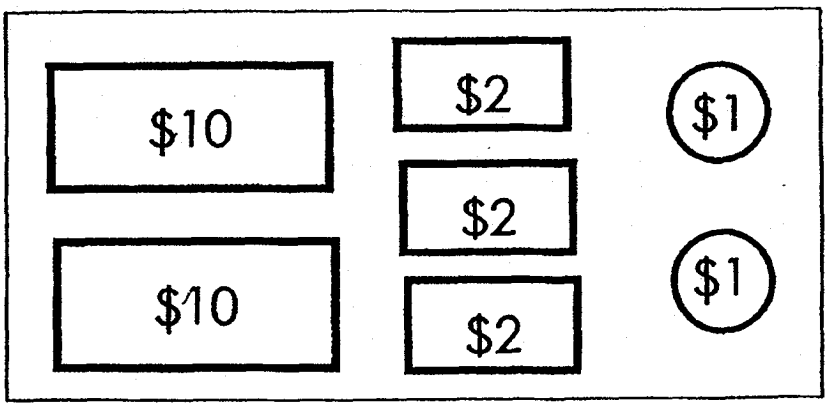

Huda has some money in her wallet.
How much money does she have?

Huda has $ ☐ .

4. 3 + 3 + 3 + 3 = ☐ groups of 3

5.

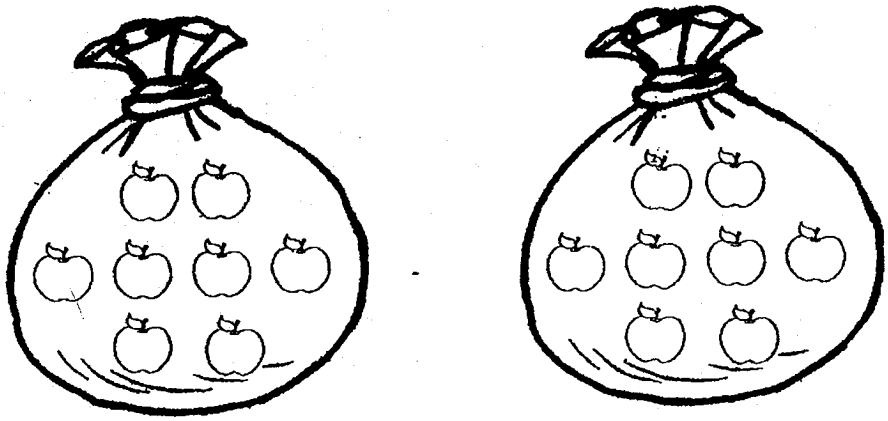

Fill in the missing numbers.

The picture shows ☐ groups of ☐ apples.

6.

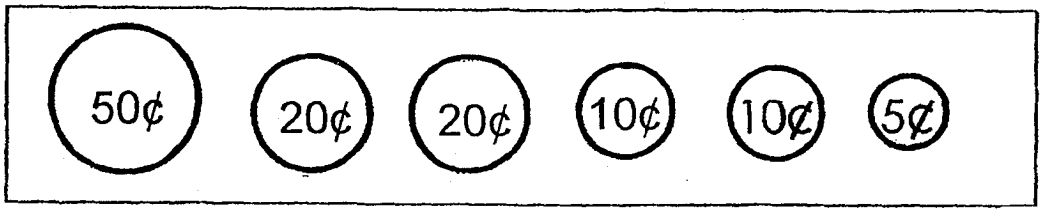

Colour 4 coins below to show $1.

7.

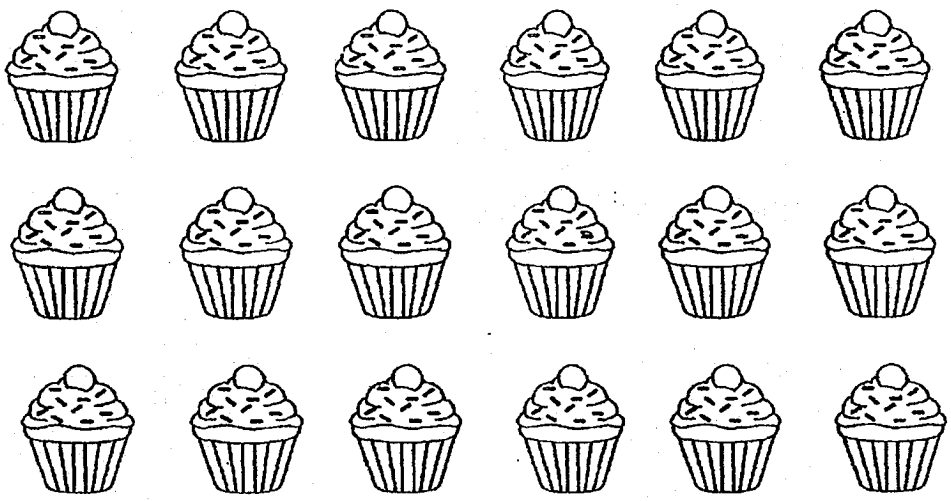

Circle the cupcakes to show **3 groups of 6**.

8.

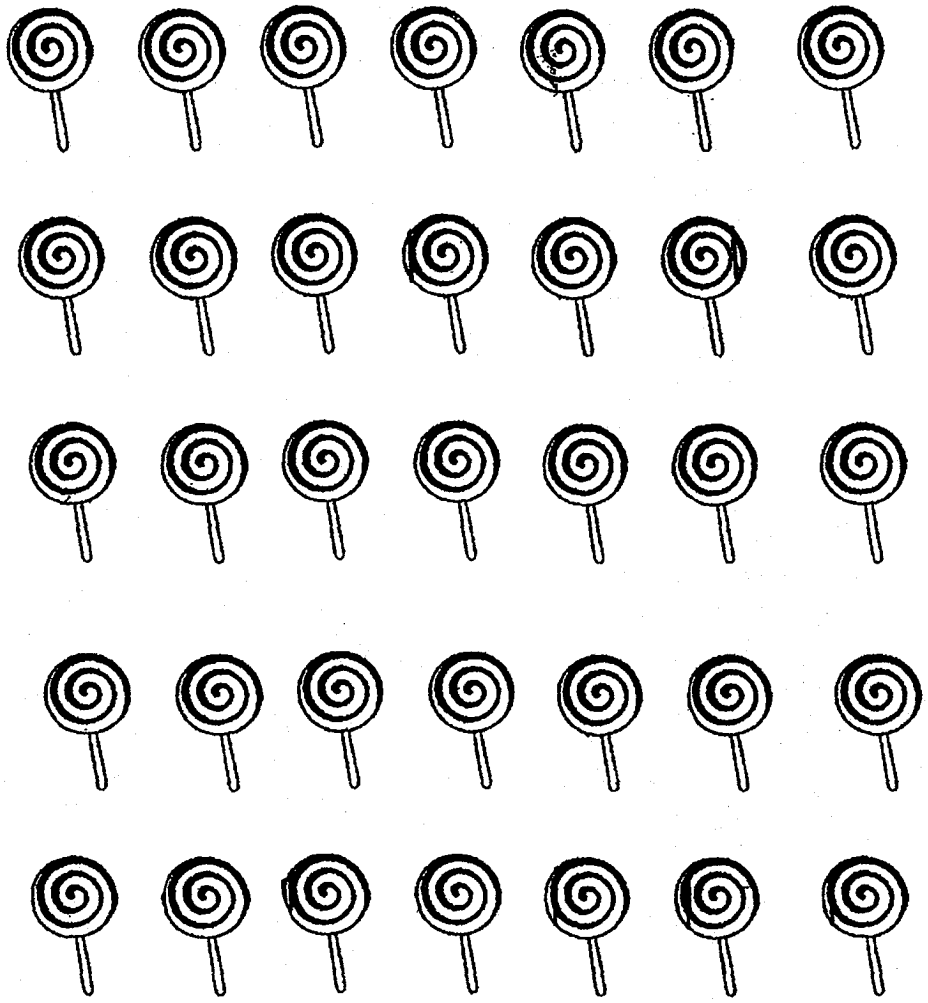

Mr Li gives 35 lollipops to 7 children.
Each child gets the same number of lollipops.
How many lollipops does each child get?

Each child gets ☐ lollipops.

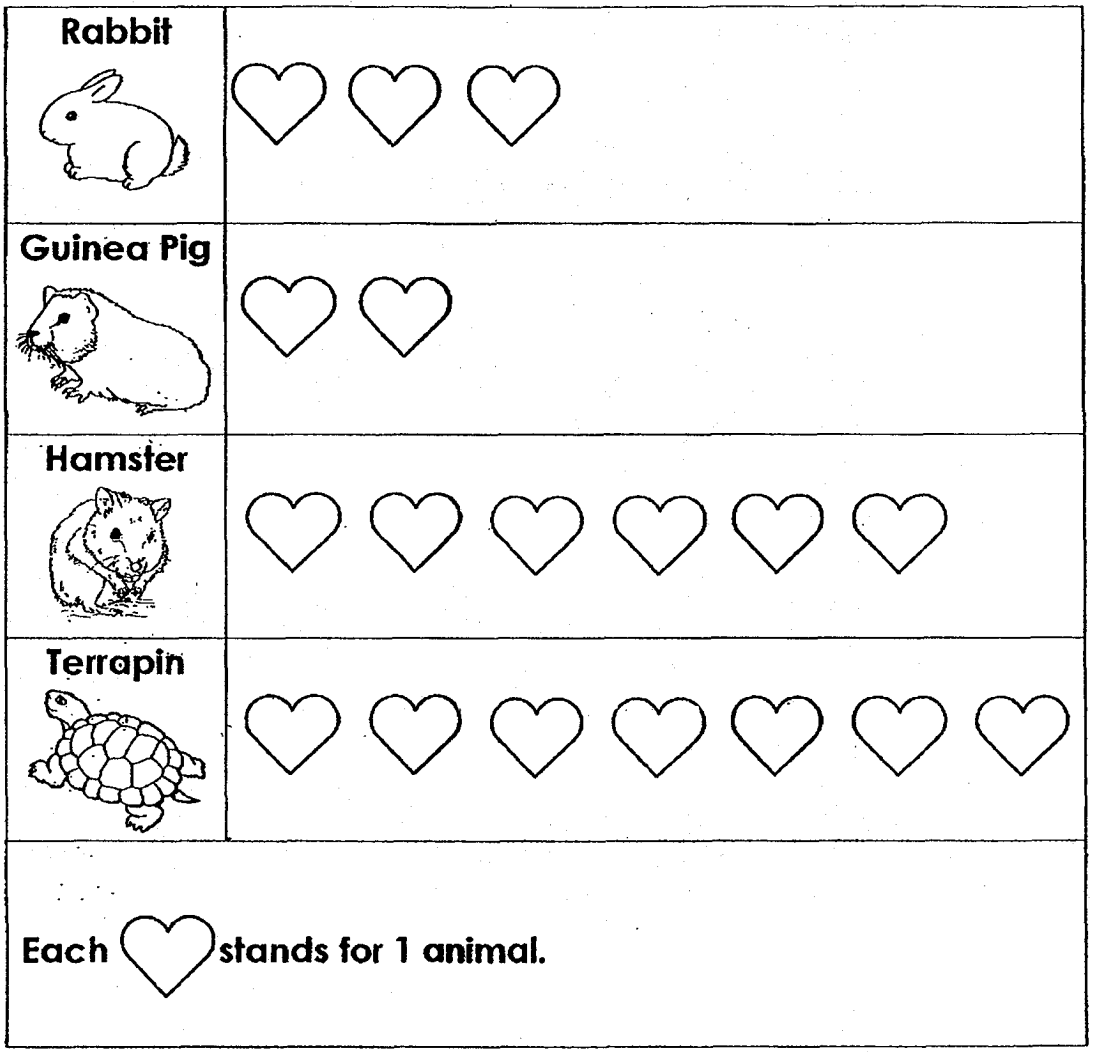

The picture graph below shows the number of pets in a pet shop. Use the graph to answer Questions 9 and 10.

Pets In A Pet Shop

9. There are ☐ more hamsters than guinea pigs.

10. There are ☐ terrapins and rabbits altogether.

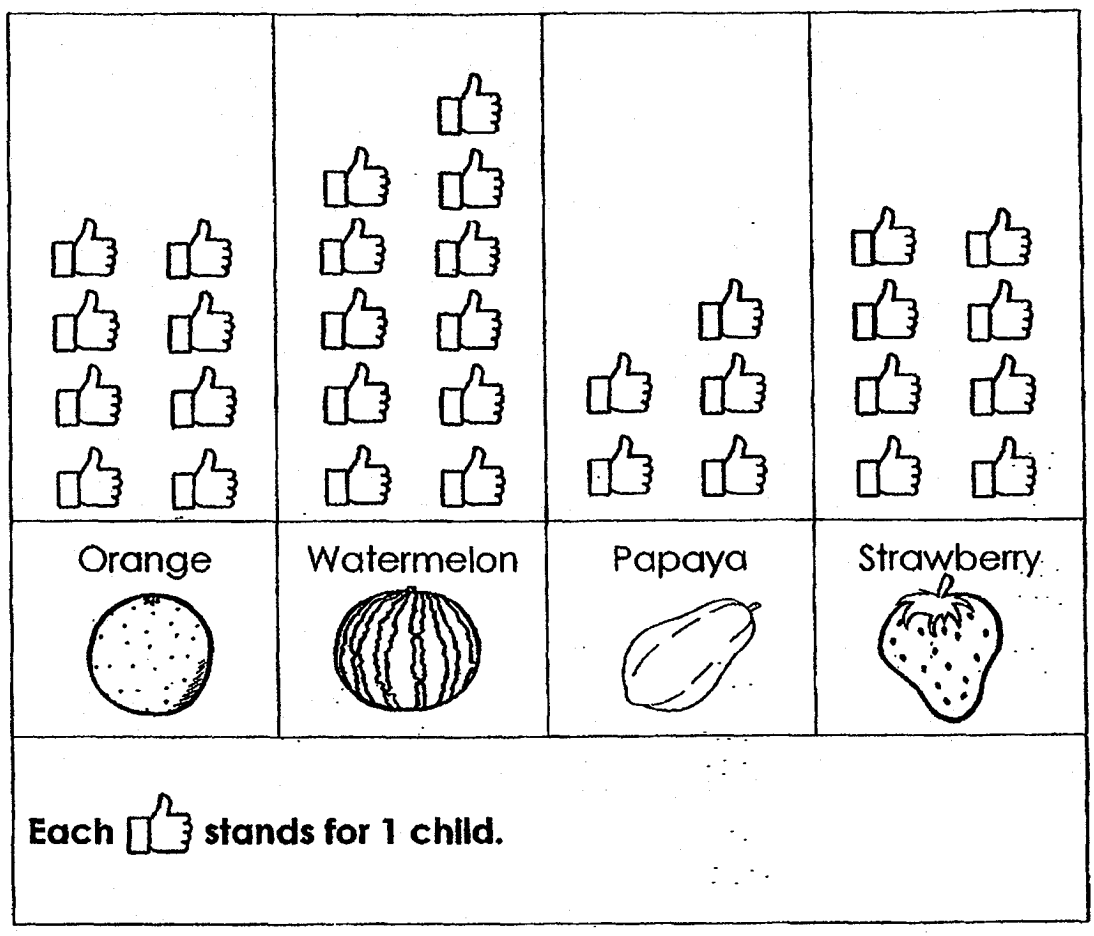

The picture graph below shows the favourite fruit of the children in Class 1A.
Use the graph to answer Questions 11 and 12.

Favourite Fruit

11. Most children like _____ .

12. The same number of children like _____ and

_____ .

13. These items are sold in a shop.

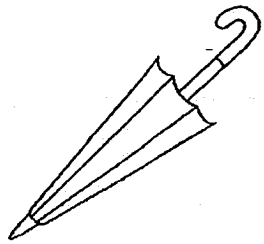	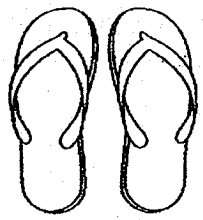	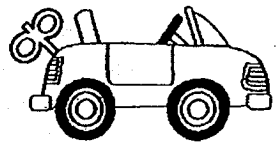
Umbrella $11	Slippers $8	Toy Car $15

Alice wants to buy an umbrella and a toy car.
How much money does she need?

$ ☐ ○ $ ☐ = $ ☐

She needs $ ☐ .

14. Devi bought a dress that costs $28.
She gave the cashier $50.
How much change did she get back?

$ ☐ ○ $ ☐ = $ ☐

She got back $ ☐

15.

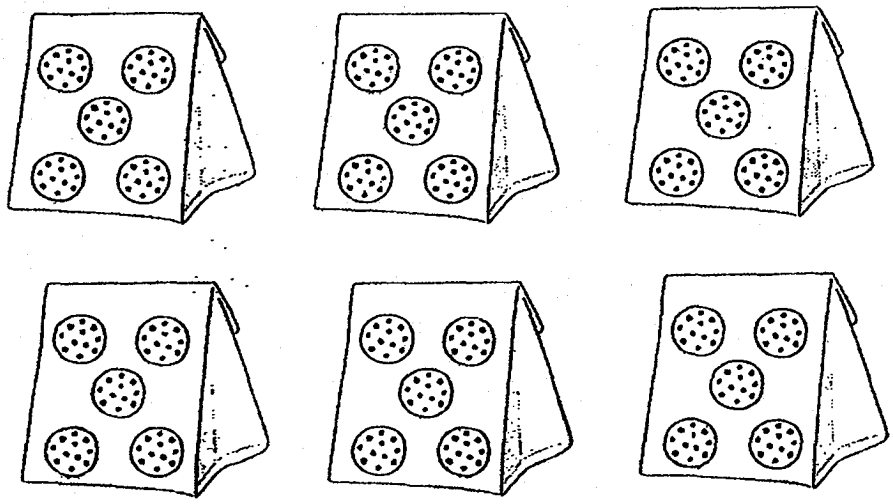

Ismail wants to buy 6 packets of cookies.
There are 5 cookies in each packet.
How many cookies does he buy altogether?

☐ ○ ☐ = ☐

He buys ☐ cookies altogether.

16. Mrs Lee has 15 buttons.
She wants give her children 5 buttons each.

(a)

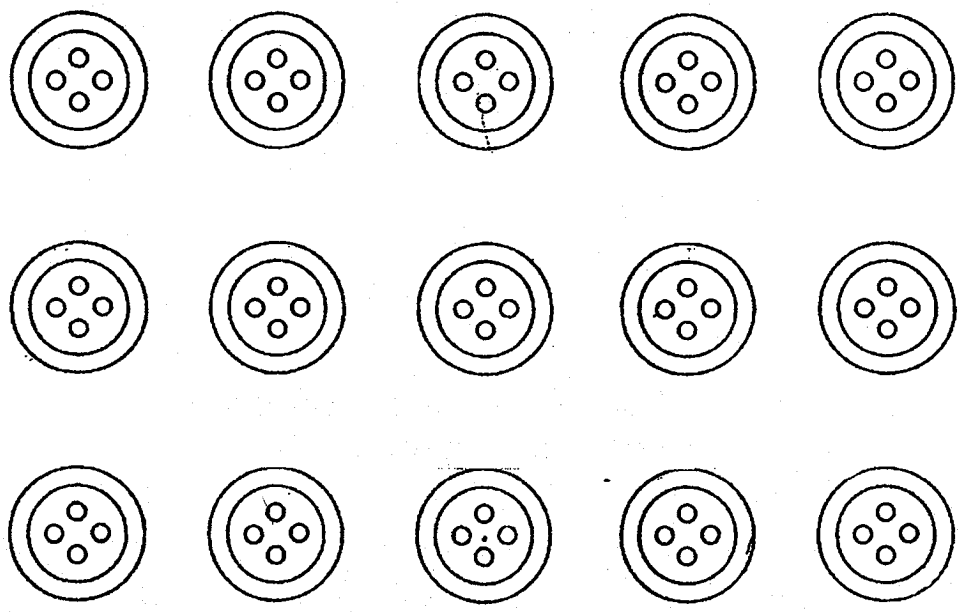

Circle the buttons in groups of 5.

(b) How many children does she have?

Mrs Lee has ☐ children.

----------End of Paper----------

SCHOOL : TAO NAN PRIMARY SCHOOL

LEVEL : PRIMARY 1
SUBJECT : MATH
TERM : 2019 REVIEW (3)

Q1) 20

Q2) 8

Q3) 28

Q4) 4

Q5) 2 , 8

Q6)

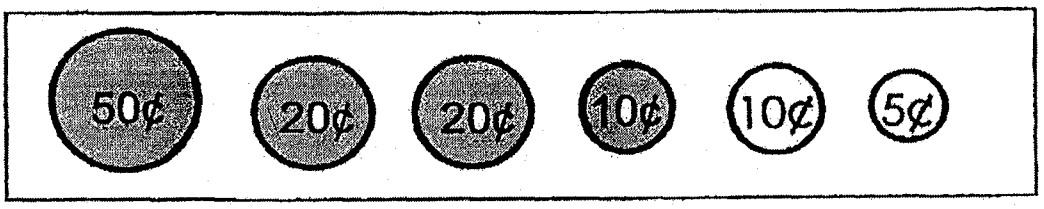

Q7)

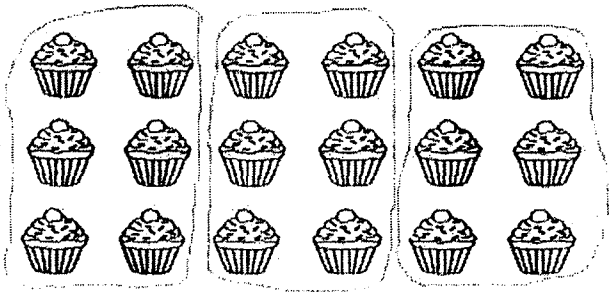

Q8) 5

Q9) 4

Q10) 10

Q11) Watermelon

Q12) Orange , strawberry

Q13) $15 + 11 = 26$

Q14) $50 - 28 = 22$

Q15) $6 \times 5 = 30$

Q16) A)

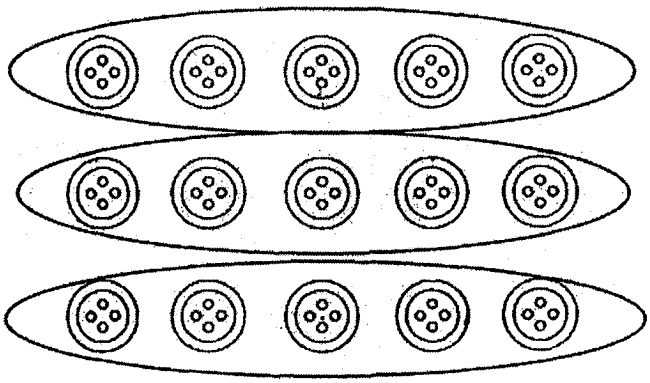

B)3